NAME _____ DATE _____

COUNTING BY TENS - UP TO 40

Circle group of 10 and write the number.

Example:

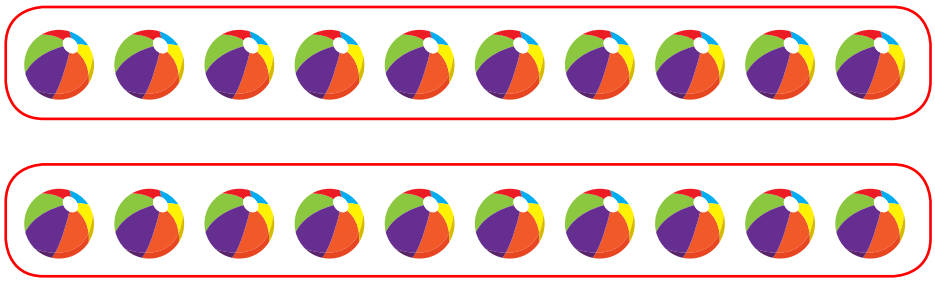

There are 20 balls.

1)

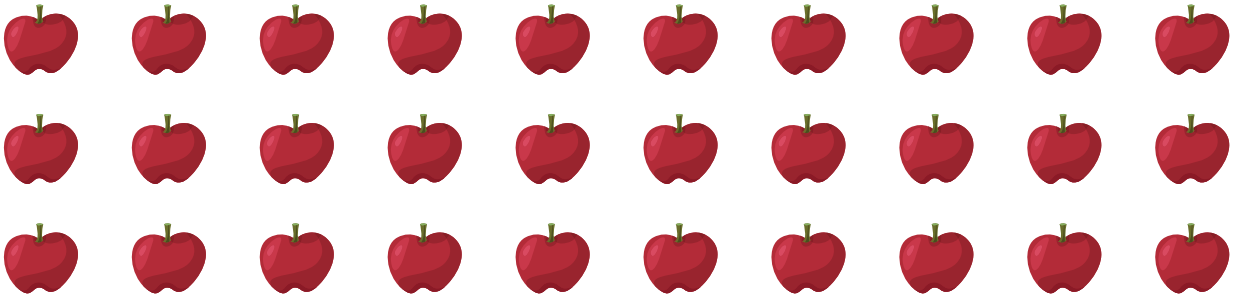

There are ____ apples.

2)

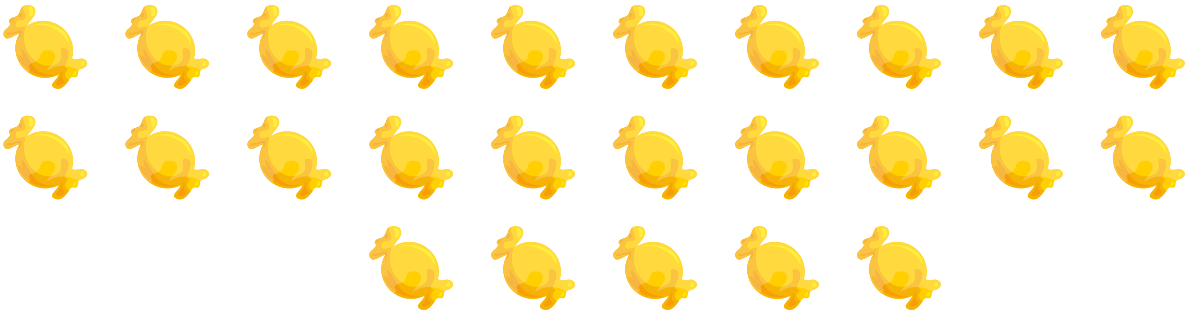

There are ____ chocolates.

3)

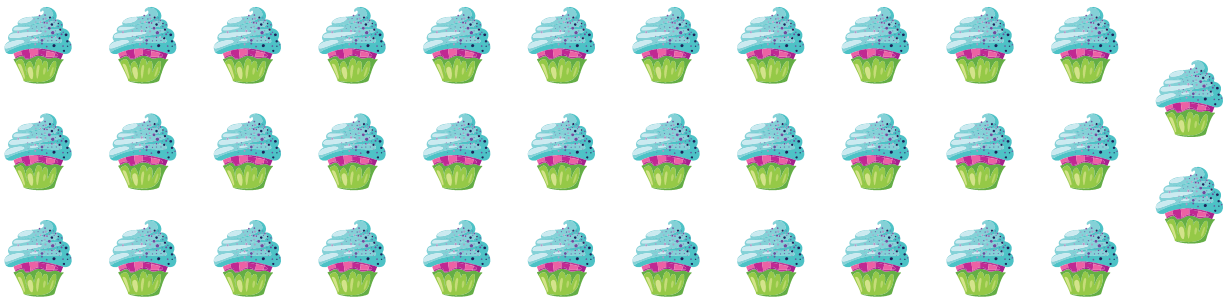

There are ____ cupcakes.

edubuzzkids.com © 2013. All Rights Reserved.